Represent numbers to 10

1 How many objects are there on each ten frame?

a)

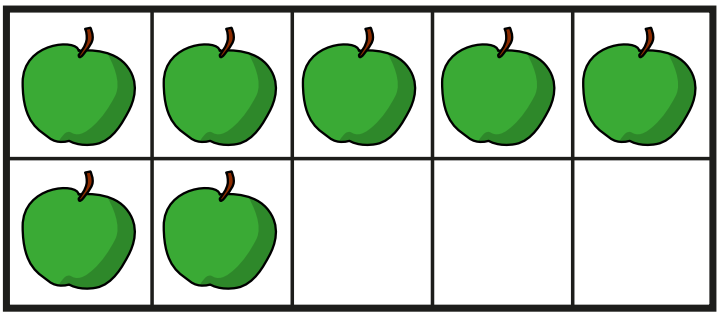

b)

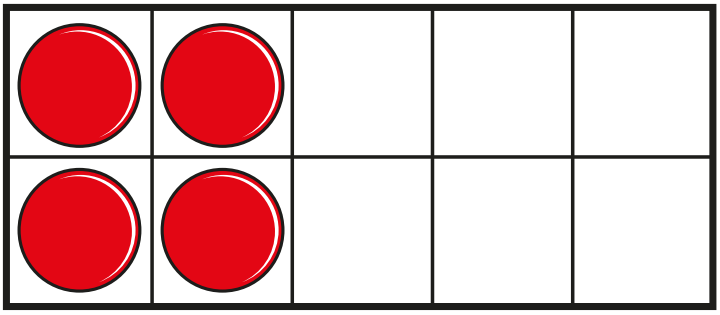

c)

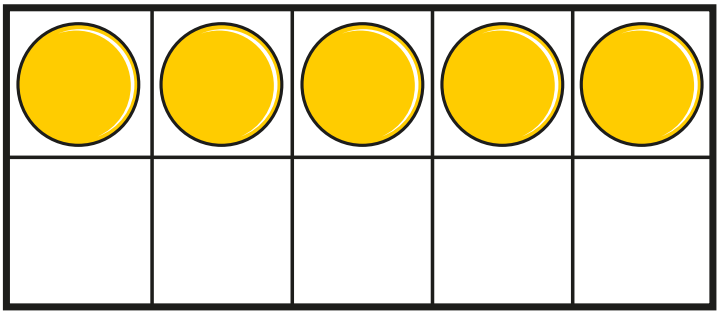

2 What numbers are shown?

a)

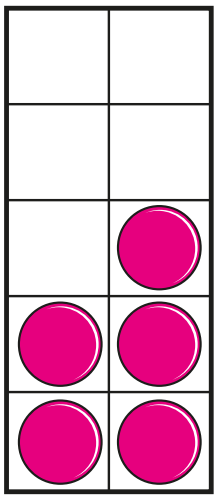

b)

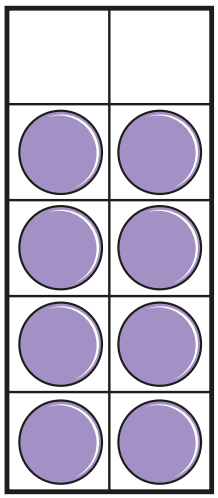

c)

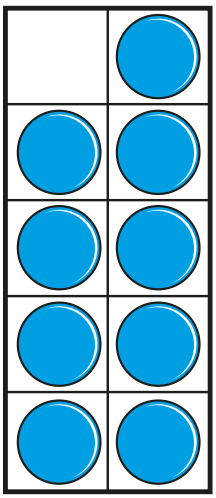

3 Kim makes some numbers on bead strings.

What numbers has she made?

a)

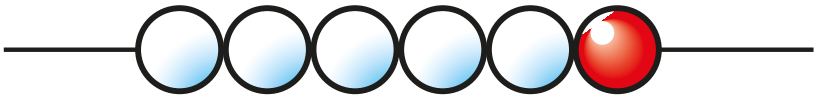

b)

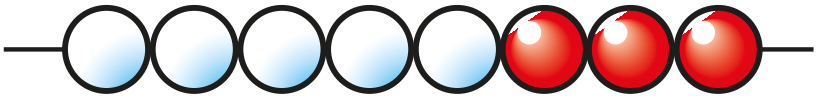

© White Rose Maths 2020