Describing movement

1

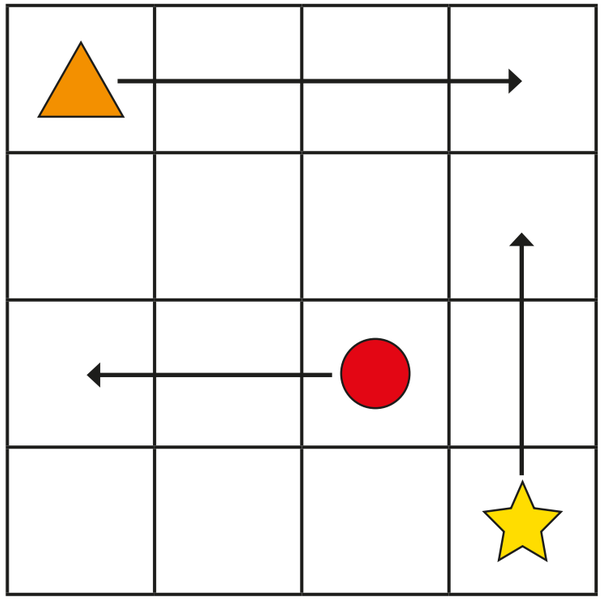

The arrows show where the shapes are moving to on the grid.

Use the word bank to help you complete the sentences.

up left right

The triangle is moving ☐ squares _____.

The star is moving ☐ squares _____.

The circle is moving ☐ squares _____.

2

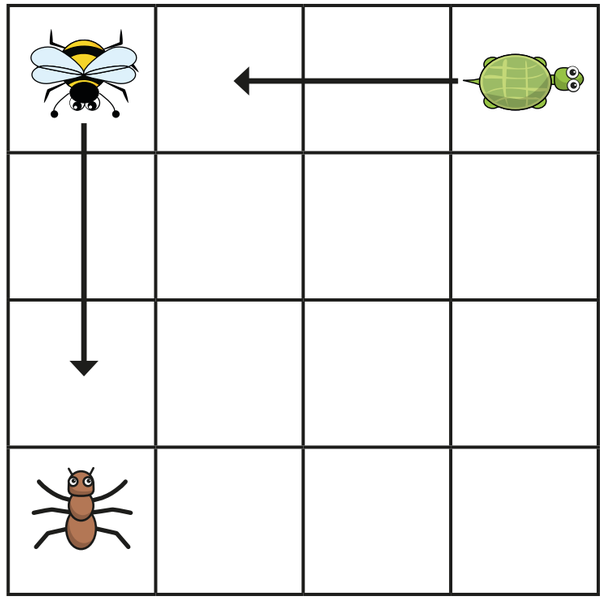

The arrows show where the animals are moving to on the grid.

a) Use the word bank to help you complete the sentences.

backwards forwards

The bee is moving ☐ squares _____.

The tortoise is moving ☐ squares _____.

b) Draw an arrow to show the ant moving 3 squares to the right.

c) Does it matter which way the animals are facing?

© White Rose Maths 2020

3 Annie, Teddy and Amir are moving on a grid.

Teddy		cinema	school
Annie			
Amir		park	shop

a) Draw an arrow to show Amir moving 2 squares forwards.

Where does Amir end up? _____

b) Draw arrows to show Annie moving 3 squares forwards and 2 squares left.

Where does she end up? _____

c) Teddy needs to get to the shop.

How could he get there?

4

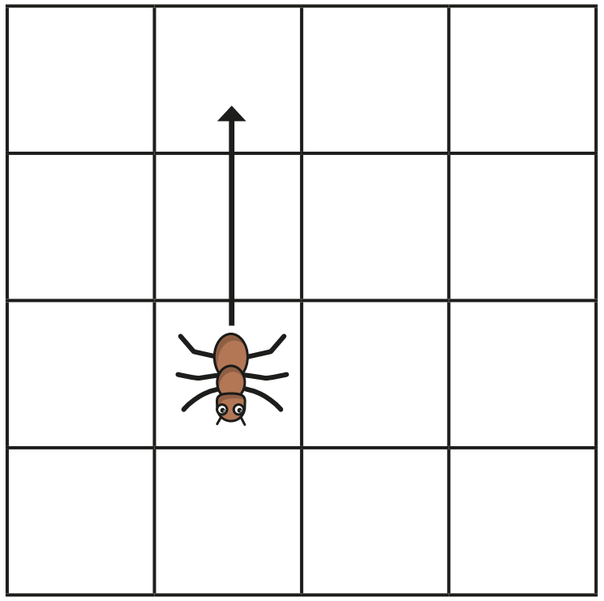

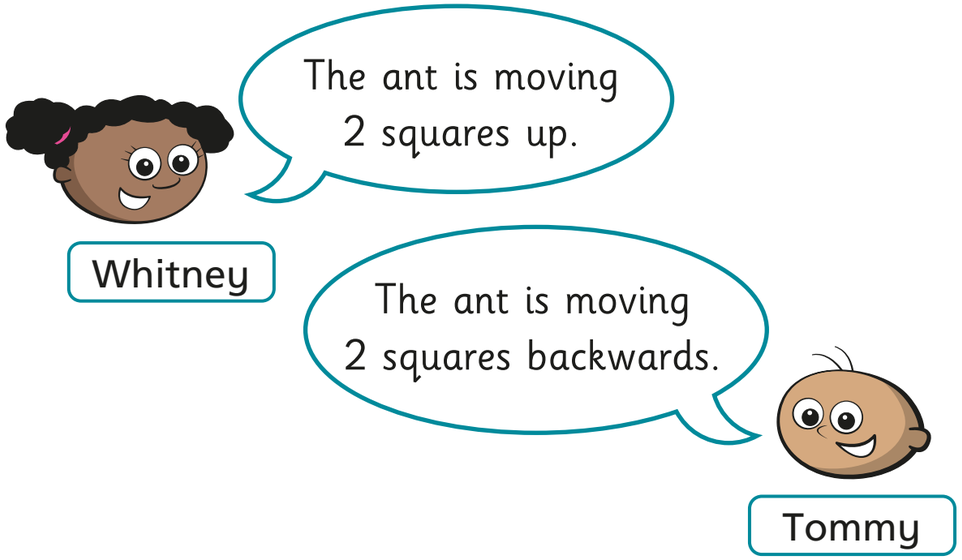

Whitney and Tommy are describing movement.

Who do you agree with? _____

Talk about it with a partner.

© White Rose Maths 2020