Dividing 2 digits by 10

1

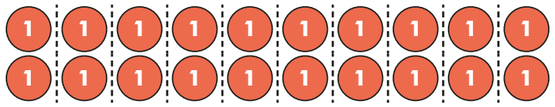

a) The array shows 20 shared between 10

Complete the calculation.

20 ÷ 10 = ☐

b)

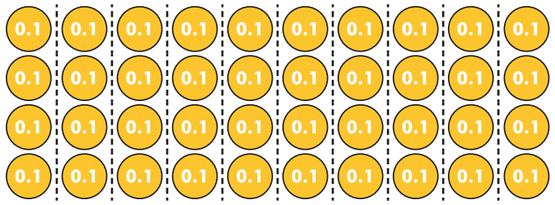

The array shows 4 shared between 10

Complete the calculation.

4 ÷ 10 = ☐

c) Complete the calculation.

24 ÷ 10 = ☐

Compare answers with a partner.

2 **a)** Draw counters to represent 30 on the place value chart.

Tens	Ones	Tenths

Complete the division.

30 ÷ 10 = ☐

Draw counters to show your answer on the place value chart.

Tens	Ones	Tenths

b) Draw counters to show 35 on the place value chart.

Tens	Ones	Tenths

Complete the division.

35 ÷ 10 = ☐

Draw counters to show your answer on the place value chart.

Tens	Ones	Tenths

c) What do you notice about your answers in parts a) and b)?

d) Complete the sentence.

When dividing by 10, you move the counters ☐ place to the _____.

© White Rose Maths 2019

3

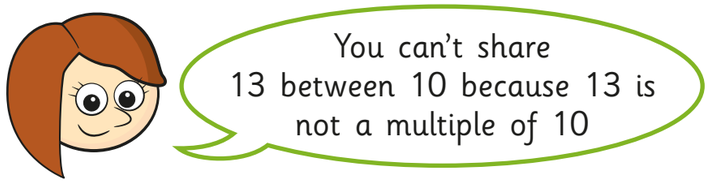

Do you agree with Rosie? _____

Explain your answer.

4

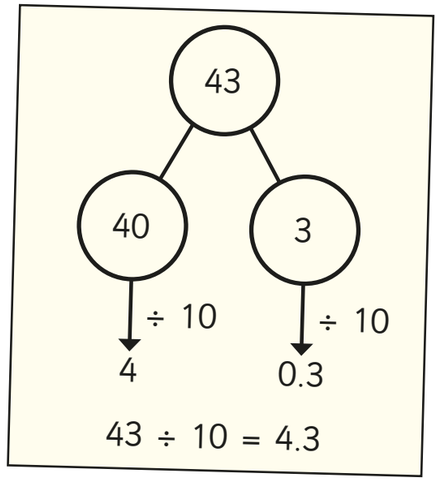

Dexter is calculating 43 ÷ 10

Here are Dexter's workings.

a) Talk to a partner about why Dexter's method works.

b)

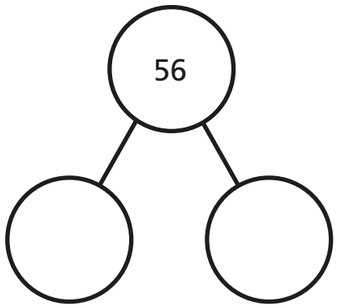

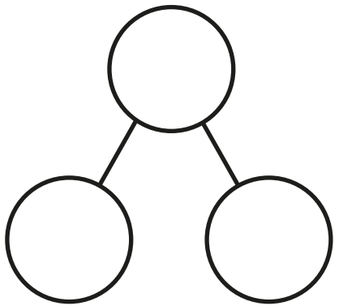

Use Dexter's method to complete the divisions.

56 ÷ 10 = ☐ 71 ÷ 10 = ☐

5 Complete the divisions.

a) 37 ÷ 10 = ☐

b) 11 ÷ 10 = ☐

c) 48 ÷ 10 = ☐

d) 99 ÷ 10 = ☐

e) 80 ÷ 10 = ☐

f) ☐ = 29 ÷ 10

g) ☐ ÷ 10 = 6.3

h) 3.9 = ☐ ÷ 10

6 This Gattegno chart shows the number 37

100	200	300	400	500	600	700	800	900
10	20	30	40	50	60	70	80	90
1	2	3	4	5	6	7	8	9
0.1	0.2	0.3	0.4	0.5	0.6	0.7	0.8	0.9
0.01	0.02	0.03	0.04	0.05	0.06	0.07	0.08	0.09

a)

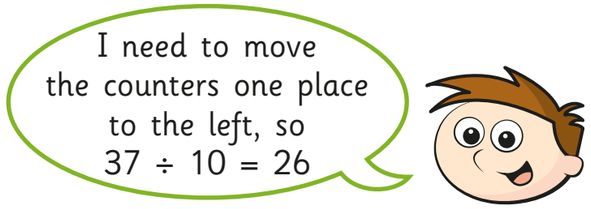

Do you agree with Teddy? _____

Explain your answer.

_____

_____

b) How can you use a Gattegno chart to divide by 10?

© White Rose Maths 2019